Name _____

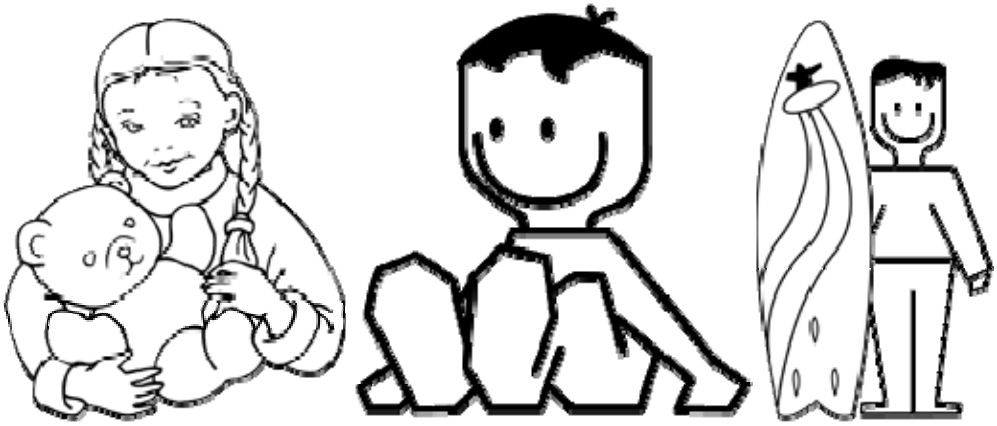

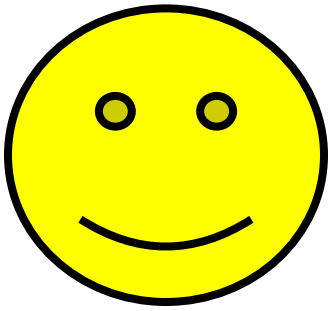

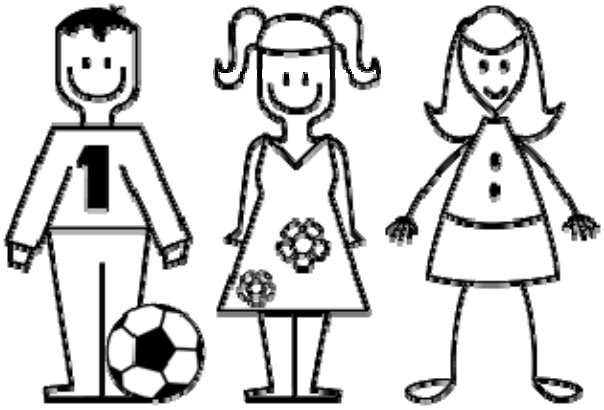

Boys, Girls, and a Happy Face

1. How many girls are above the happy face? _____

2. How many boys are below the happy face? _____

3. How many boys are above the happy face? _____

4. How many girls are below the happy face? _____

5. How many boys are in the entire picture? _____

©www.LittleWorksheets.com