Name _____ Date _____

Partition Rectangles into Two and Four Equal Shares

Draw a line through the rectangle to make two equal halves.

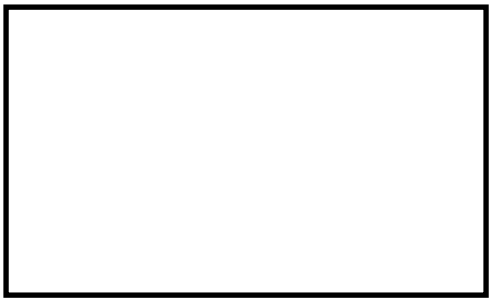

Draw lines through the rectangle to make four equal quarters.

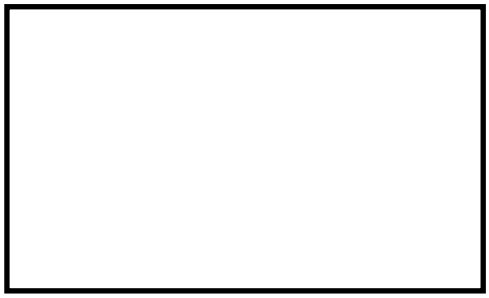

©www.LittleWorksheets.com

Name _____ Date _____

Partition Rectangles into Two and Four Equal Shares

Draw a line through the rectangle to make two equal halves.

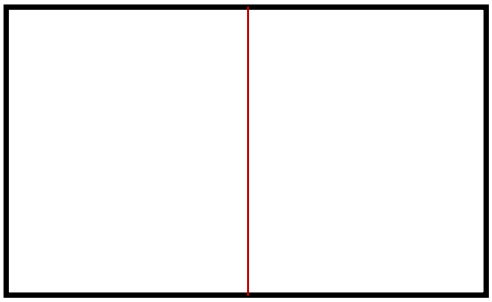

Draw lines through the rectangle to make four equal quarters.

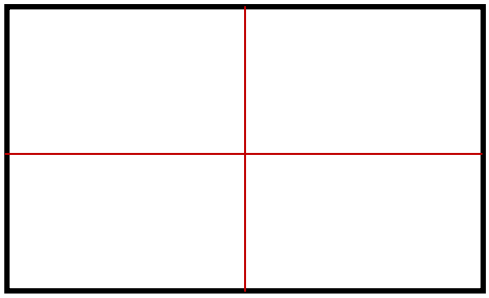

©www.LittleWorksheets.com