Name _____ Date _____

Elapsed Time

In this worksheet, we will practice determining elapsed time. In this worksheet, we will look at two clocks and decide how much time has passed between the time on the first clock and the time on the second clock.

For example:

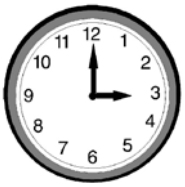

and

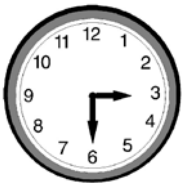

How much time has passed between the two clocks on the left?

The short (hour) hand did not move, so no hours have passed. The long (minute) hand moved from the 12 to the 6- passing 6 numbers on the clock. Since the space from one number to the other = 5 minutes (6 x 5 = 30) 30 minutes have passed.

Exercise Questions:

1.

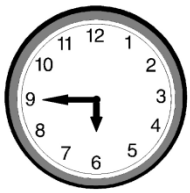

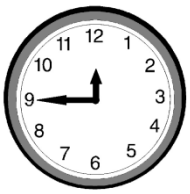

How much time has elapsed?

_____ hours _____ minutes

2.

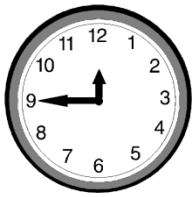

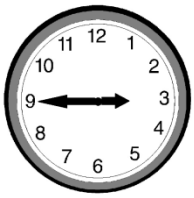

How much time has elapsed?

_____ hours _____ minutes

3.

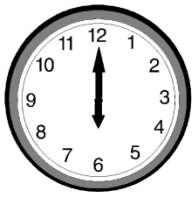

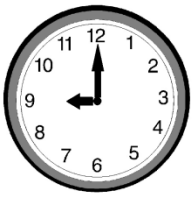

How much time has elapsed?

_____ hours _____ minutes

4.

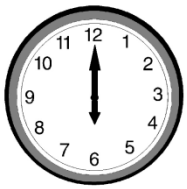

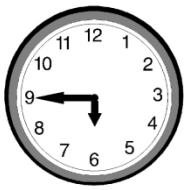

How much time has elapsed?

_____ hours _____ minutes

5.

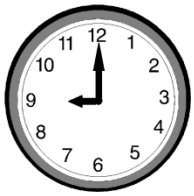

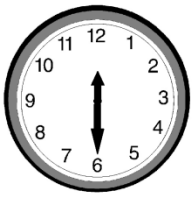

How much time has elapsed?

_____ hours _____ minutes

6.

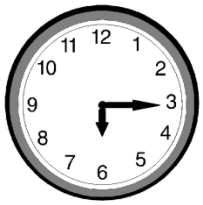

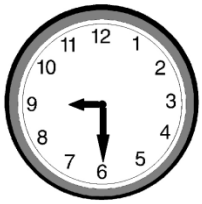

How much time has elapsed?

_____ hours _____ minutes

©www.LittleWorksheets.com

Answer Key

Elapsed Time

In this worksheet, we will practice determining elapsed time. In this worksheet, we will look at two clocks and decide how much time has passed between the time on the first clock and the time on the second clock.

For example:

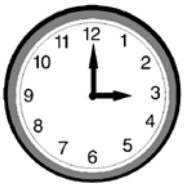

and

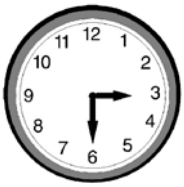

How much time has passed between the two clocks on the left?

The short (hour) hand did not move, so no hours have passed. The long (minute) hand moved from the 12 to the 6- passing 6 numbers on the clock. Since the space from one number to the other = 5 minutes (6 x 5 = 30) 30 minutes have passed.

Exercise Questions:

1.

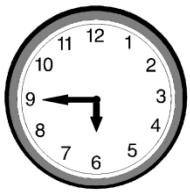

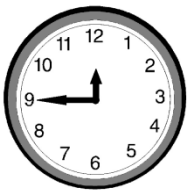

How much time has elapsed?

_6__ hours _0__ minutes

2.

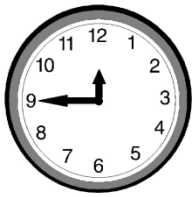

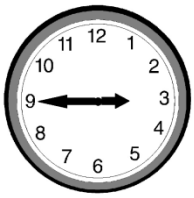

How much time has elapsed?

_3__ hours _0__ minutes

3.

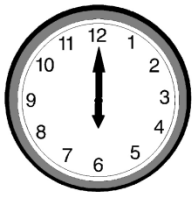

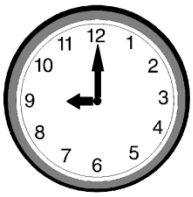

How much time has elapsed?

_3__ hours _0__ minutes

4.

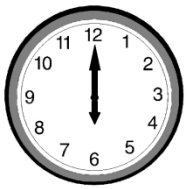

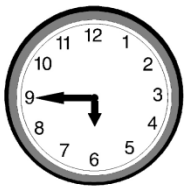

How much time has elapsed?

_0__ hours _45__ minutes

5.

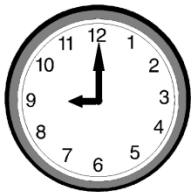

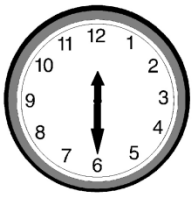

How much time has elapsed?

_3__ hours _30_ minutes

6.

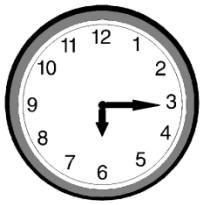

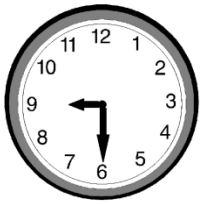

How much time has elapsed?

_3__ hours _15_ minutes

©www.LittleWorksheets.com