Name _____ Date _____

# Describing Objects by Weight

In this worksheet, we will practice describing objects by their weights.

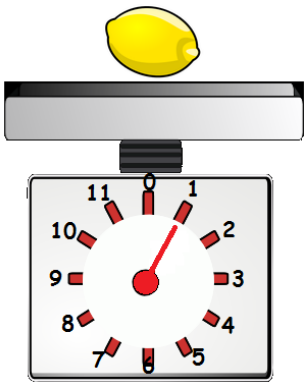

For example, the scale on the right points to 1.

So, the lemon weighs 1 lb.

Exercise Questions:

**1.**

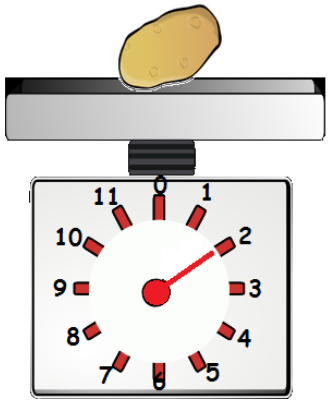

How much does the potato weigh?

_____ lbs.

**2.**

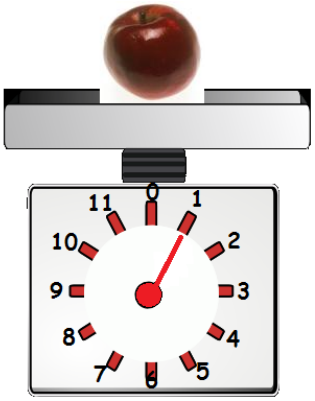

How much does the apple weigh?

_____ lbs.

**3.**

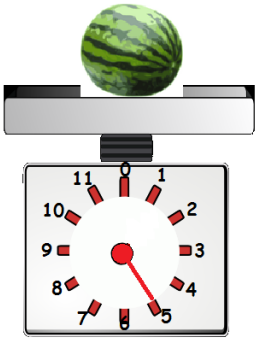

How much does the watermelon weigh?

_____ lbs.

**4.**

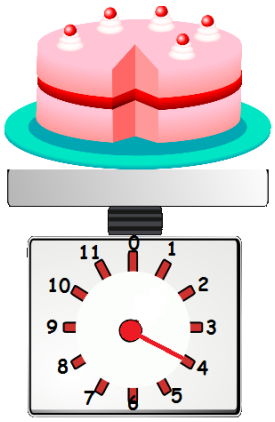

How much does the cake weigh?

_____ lbs.

**5.** Circle the scale that has the heaviest object.

©www.LittleWorksheets.com

**Answer Key**

# Describing Objects by Weight

In this worksheet, we will practice describing objects by their weights.

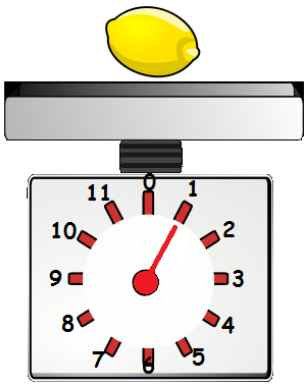

For example, the scale on the right points to 1.

So, the lemon weighs 1 lb.

Exercise Questions:

**1.**

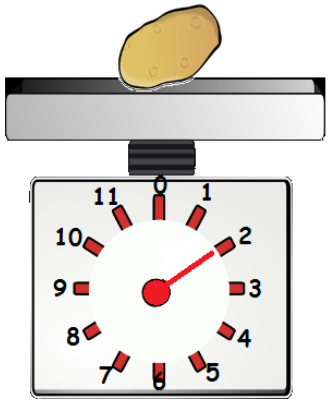

How much does the potato weigh?

_2_ lbs.

**2.**

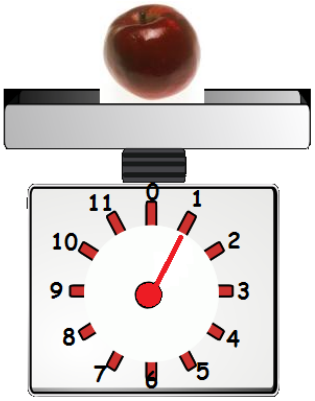

How much does the apple weigh?

_1_ lbs.

**3.**

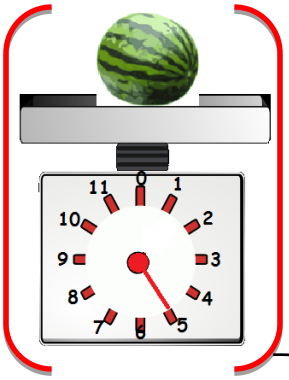

How much does the watermelon weigh?

_5_ lbs.

**4.**

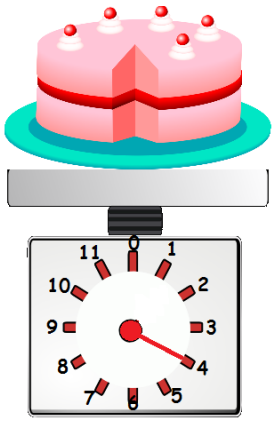

How much does the cake weigh?

_4_ lbs.

**5.** Circle the scale that has the heaviest object.

©www.LittleWorksheets.com

## Answer Key

©www.LittleWorksheets.com