Name _____

Circle the set or sets in each row that have less than the number shown.

1	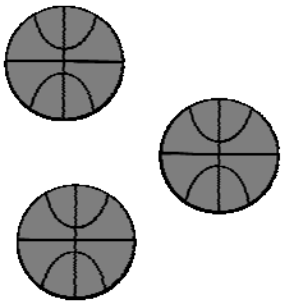	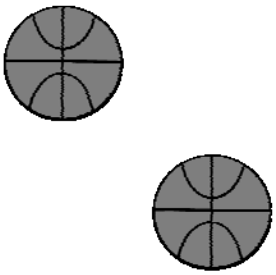	
2	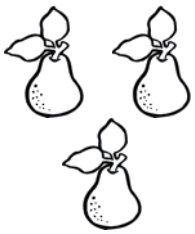	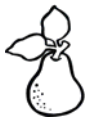	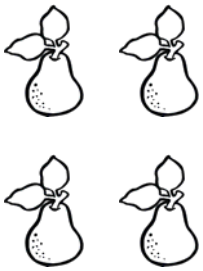
3	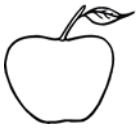	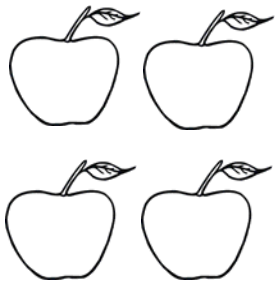	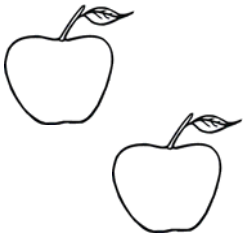
4	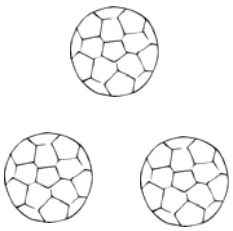	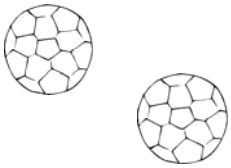	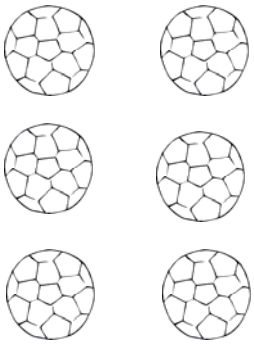

©www.LittleWorksheets.com