Name _____

Circle the set or sets in each row that have less than the number shown.

5	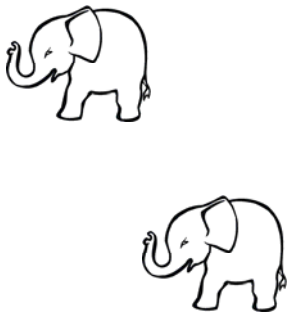	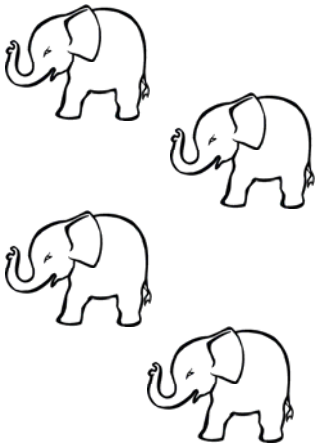	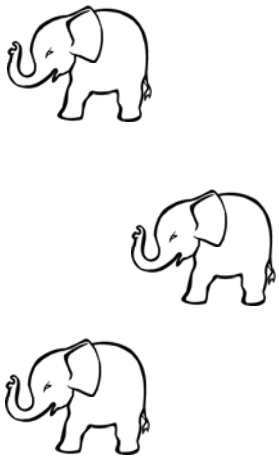
6	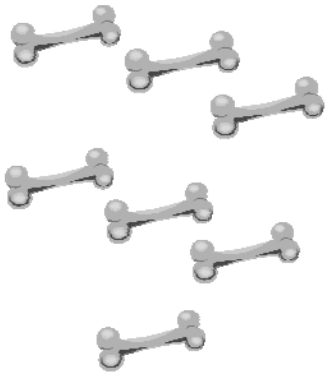	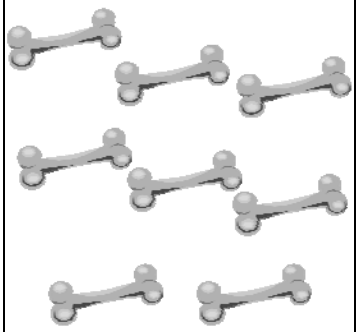	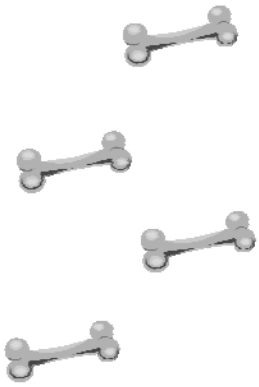
7	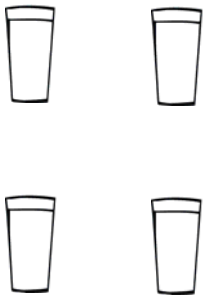	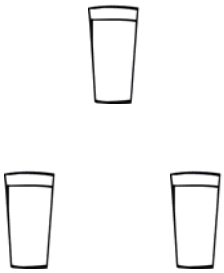	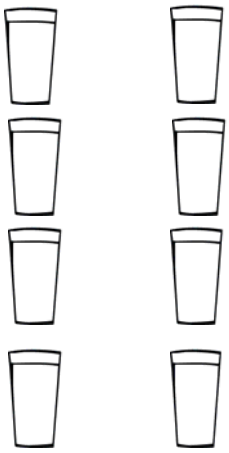

©www.LittleWorksheets.com