Name _____

Circle the set or sets in each row that have less than the number shown.

9	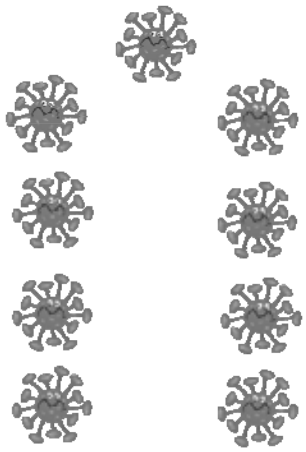	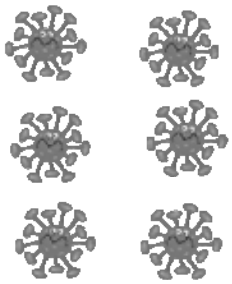	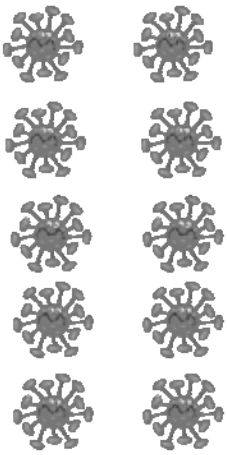
8	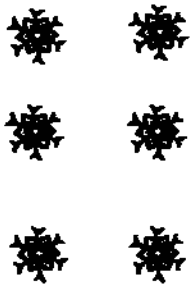	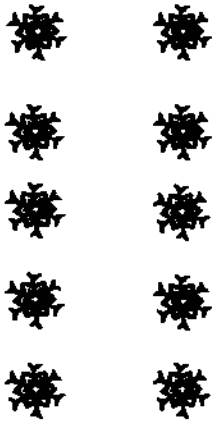	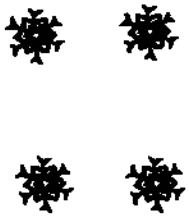
10	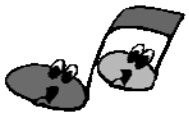	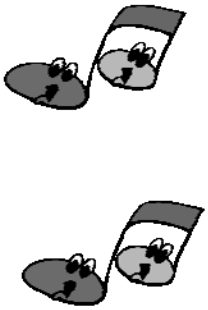	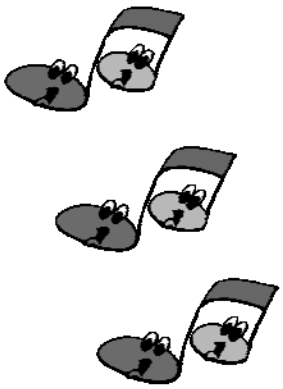

©www.LittleWorksheets.com