Name _____

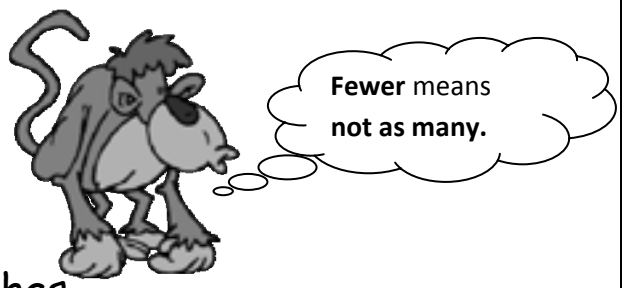

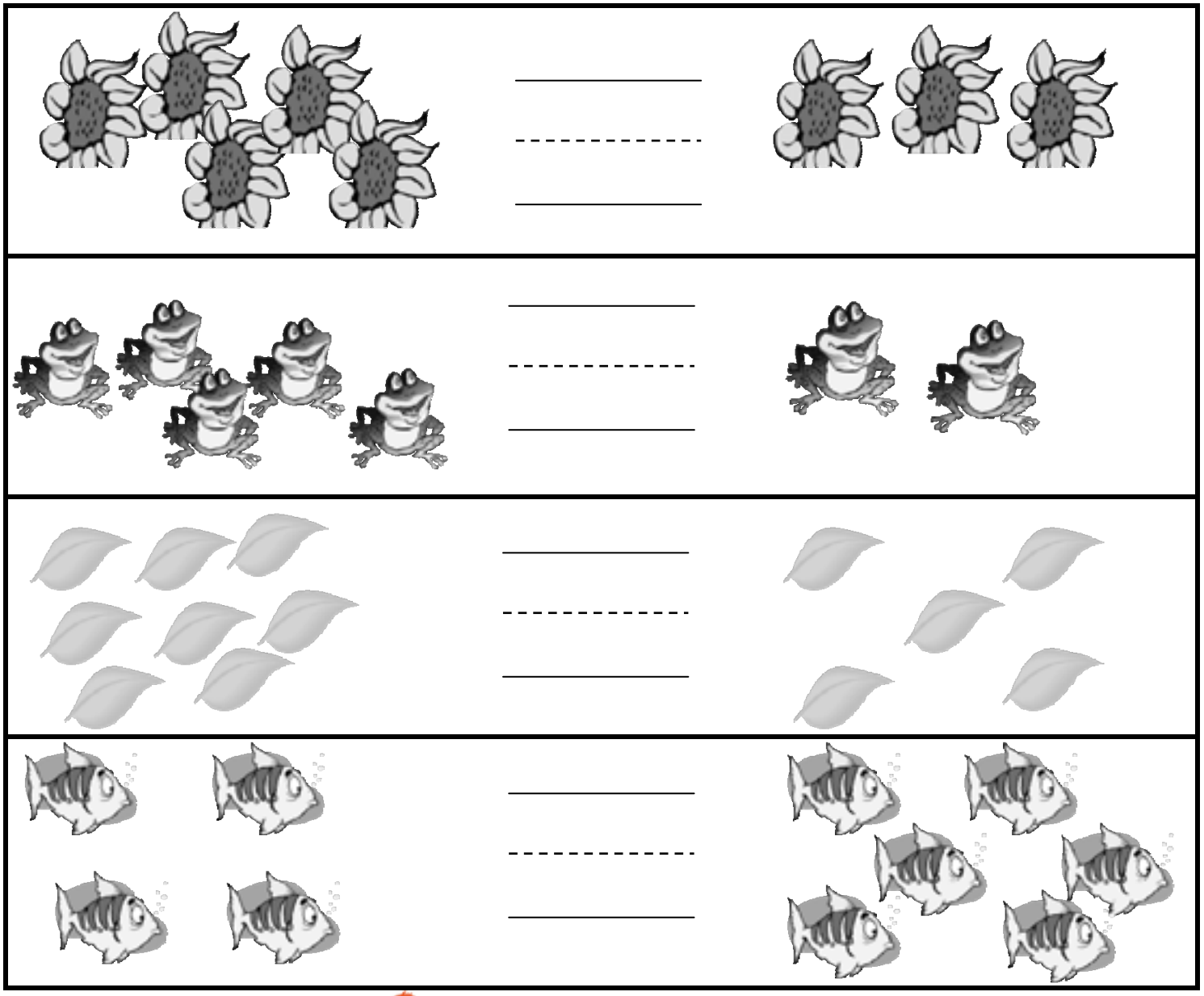

Circle the group that has the **lesser** number of objects.

Write the number for the group that has **less** objects.

©www.LittleWorksheets.com