Name _____ Date _____

Reading Temperatures from a Thermometer

In this worksheet, we will practice reading temperatures from a thermometer. The first problem is done for you.

Exercise Questions:

1.

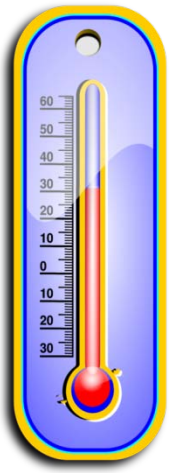

[30 °] or 60°

2.

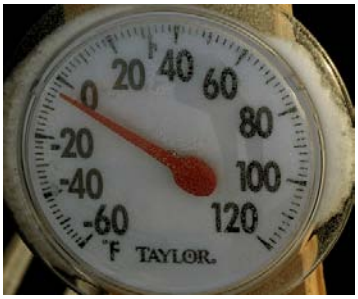

_____ °

-4° or 120 °

3.

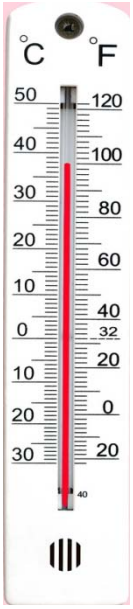

30° or 100 °

4.

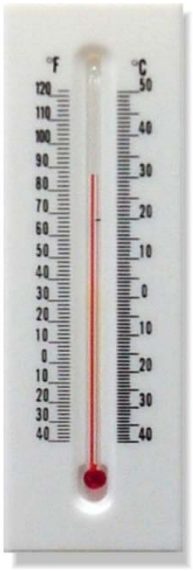

25 ° or 86°

5.

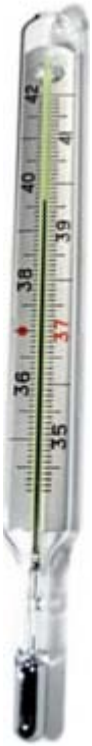

39.6° or 36.5°

©www.LittleWorksheets.com

Answer Key

Reading Temperatures from a Thermometer

In this worksheet, we will practice reading temperatures from a thermometer. The first problem is done for you.

Exercise Questions:

1.

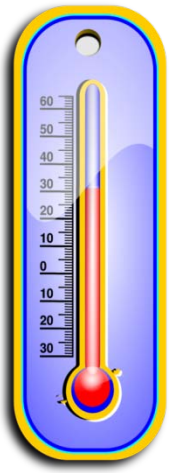

[30 °] or 60°

2.

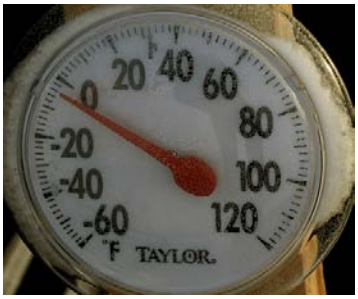

_____ °

[-4°] or 120 °

3.

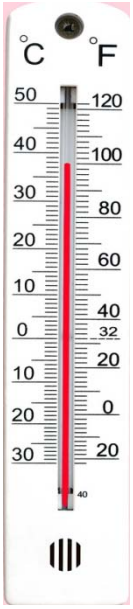

30° or [100 °]

4.

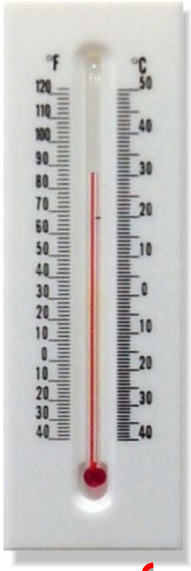

25 ° or [86°]

5.

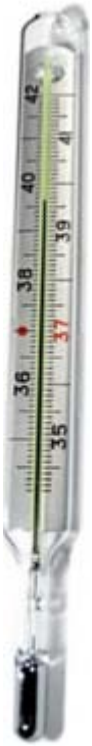

[39.6°] or 36.5°

©www.LittleWorksheets.com