Name _____ Date _____

What's the Temperature?

In this worksheet, we will practice reading temperatures from a drawing of a thermometer. The first problem is done for you.

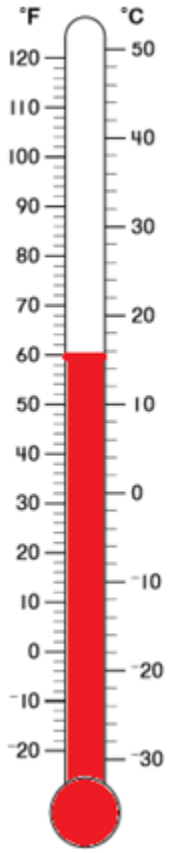

__60__ °

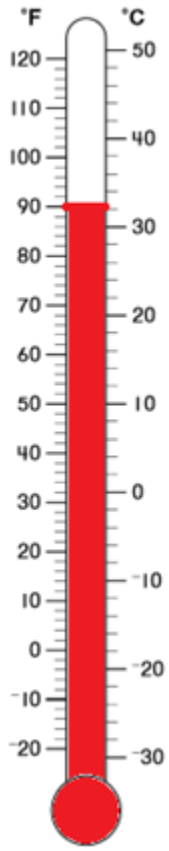

_____ °

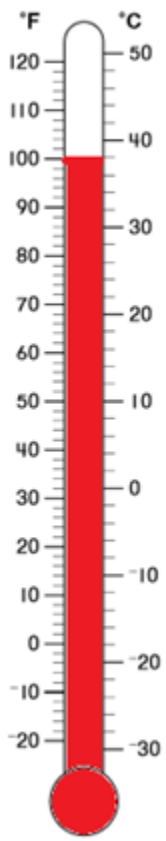

_____ °

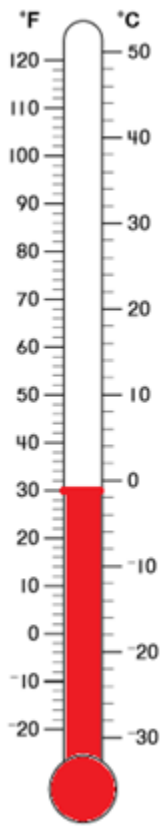

_____ °

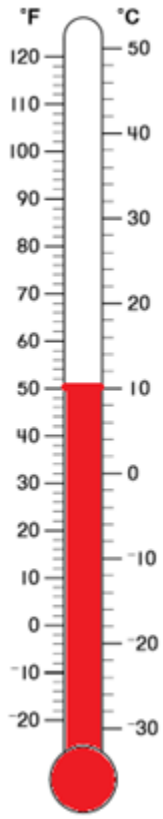

_____ °

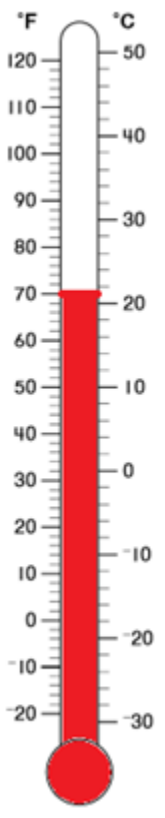

_____ °

©www.LittleWorksheets.com

Answer Key

What's the Temperature?

In this worksheet, we will practice reading temperatures from a drawing of a thermometer. The first problem is done for you.

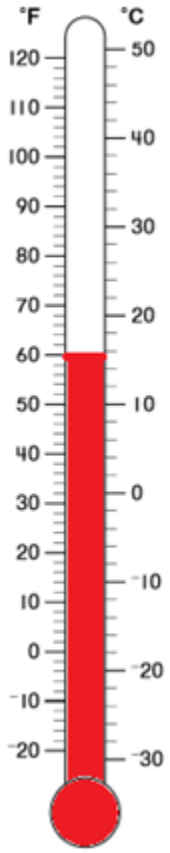

__60__ °

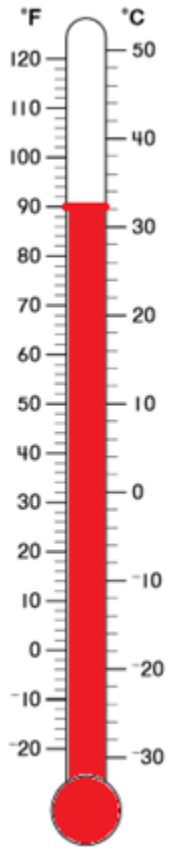

__90__ °

(or 32 °)

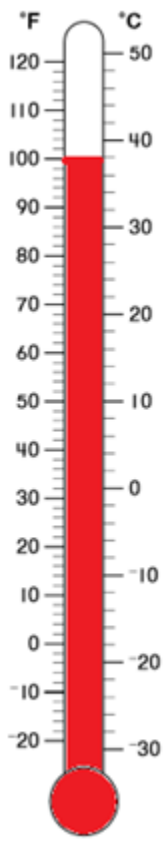

__100__ °

(or 38°)

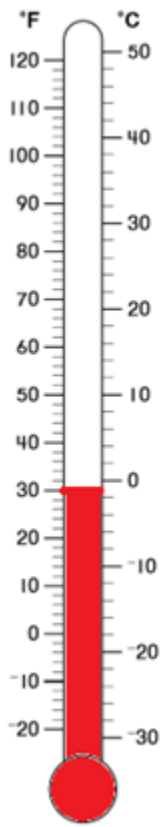

__30__ °

(or -1°)

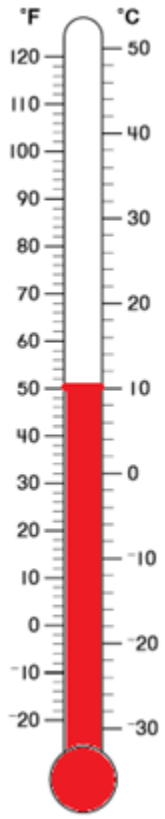

__50__ °

(or 10°)

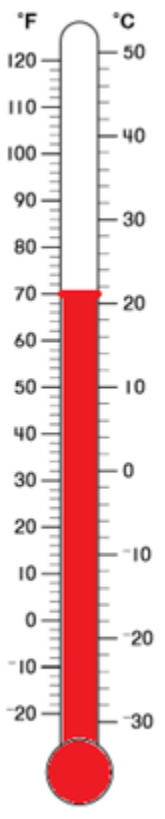

__70__ °

(or 21°)

©www.LittleWorksheets.com

Answer Key

©www.LittleWorksheets.com

Answer Key

©www.LittleWorksheets.com