Name _____

Hide and Seek

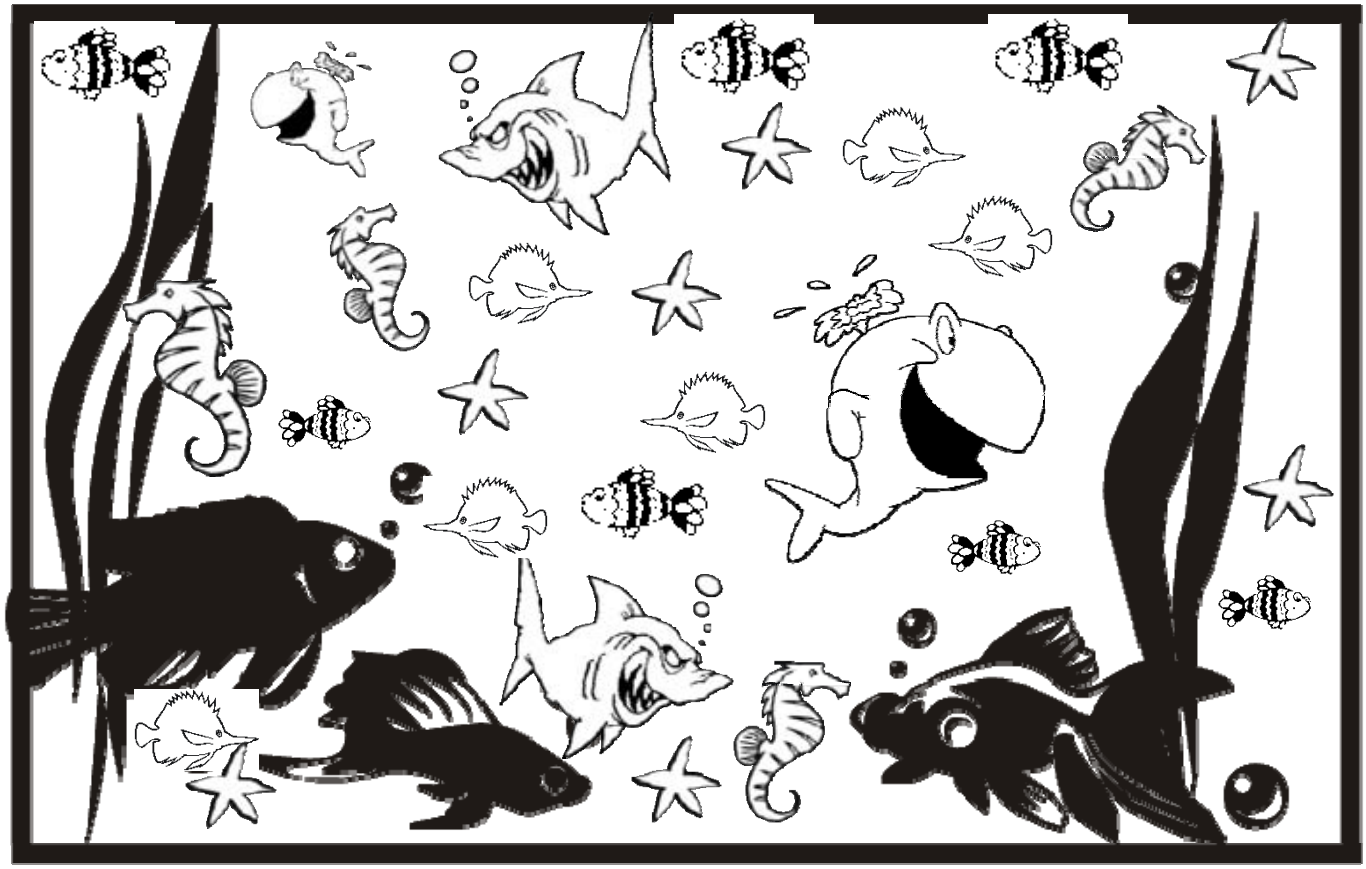

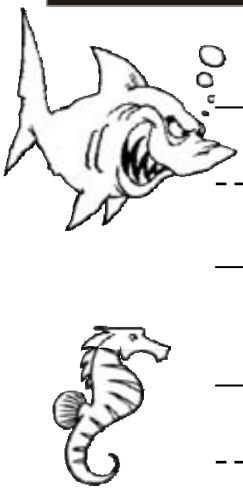

COUNT the number of times each fish appears in the picture and WRITE the number next to each fish. For each pair of fish, CIRCLE the one that has more than the other.

_____

_____

_____

_____

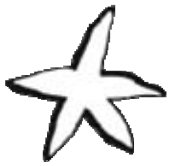

_____

_____

_____

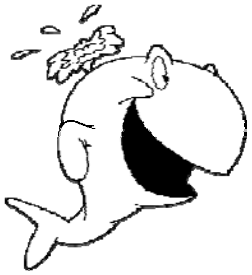

_____

_____

_____

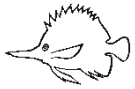

_____

_____

_____

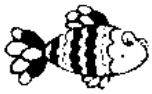

_____

_____

_____

©www.LittleWorksheets.com