Name _____

Watch it!

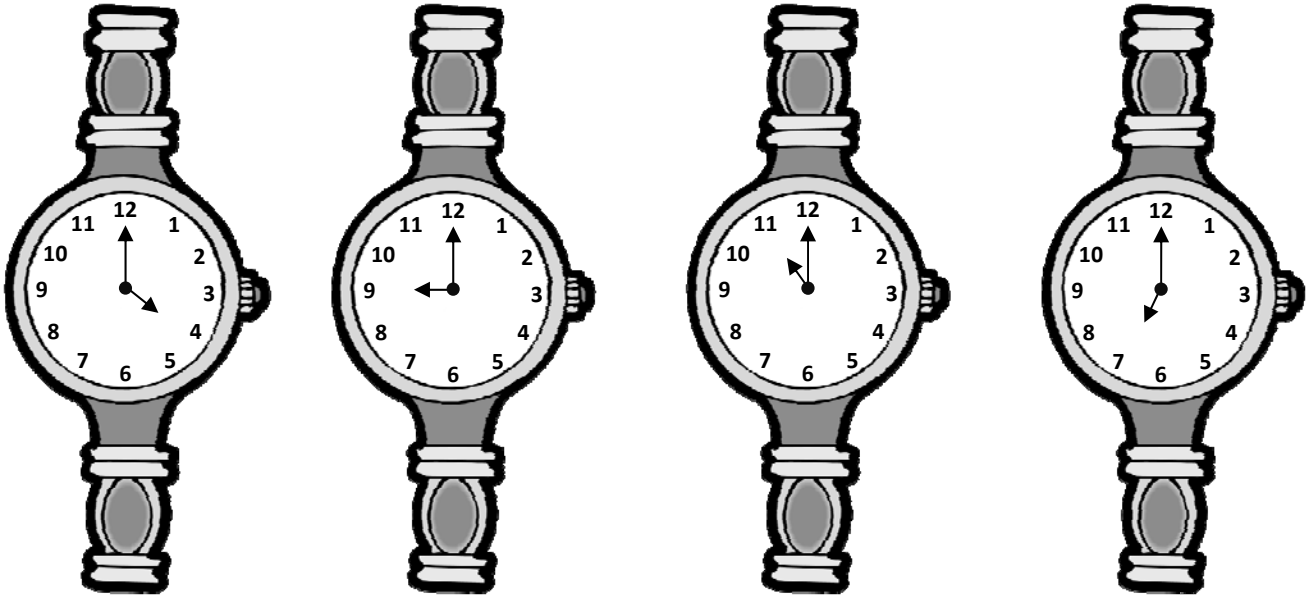

Look at the watches.

What time is it on the each watch?

Find and draw a line to the correct time.

10:00

2:00

12:00

3:00

4:00

6:00

11:00

1:00

5:00

7:00

8:00

9:00

©www.LittleWorksheets.com